



Match the Amounts




Draw a line to show the correct value of the dollars and the coins.


1





2




3



4



5



6

